Equations of Tangents 2

1. A curve has equation $y = x^3 - 4x^2 + 6$. Find the equation of the tangent to this curve at the point (2,-2).

2.

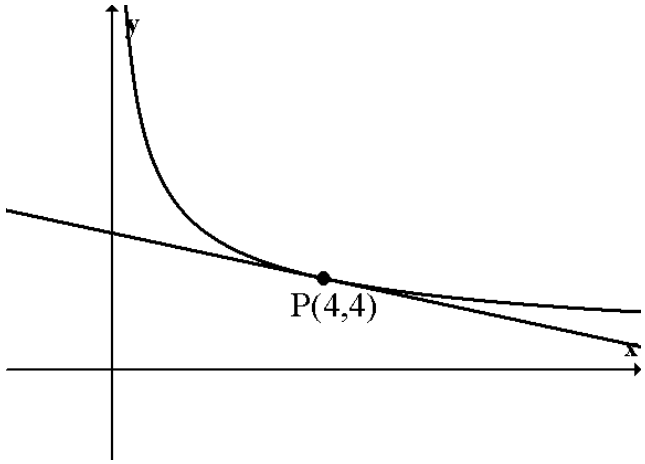

A curve has equation $y = \dfrac{8}{\sqrt{x}}$.

   Find the equation of the tangent to this curve at the point P(4,4).

3. Find the equation of the tangent to the curve $f(x) = x^2 + 4\sqrt{x}$ at the point where x = 1.

4.

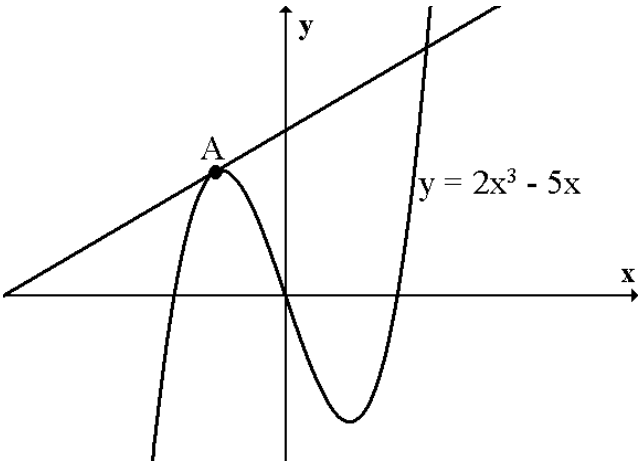

The diagram shows part of the curve $y = 2x^3 - 5x$. Find the equation of the tangent to this curve at the point A, where x = -1.

5.

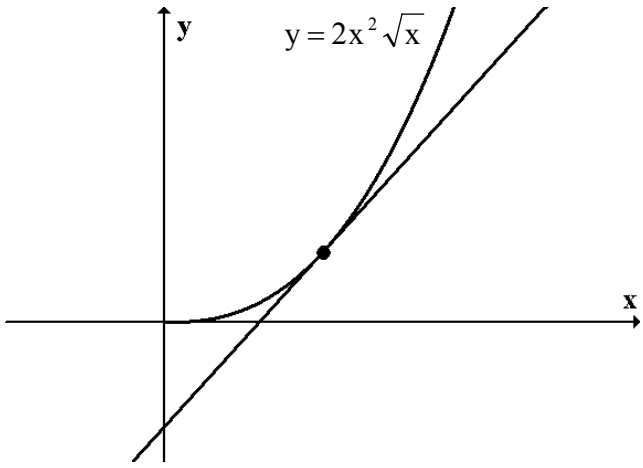

Find the equation of the tangent to the curve $f(x) = 2x^2\sqrt{x}$ at the point where x = 1.

6. A curve has equation $y = \dfrac{4x - x^2}{\sqrt{x}}$. Find the equation of the tangent to this curve at the point T, where x = 4.

7. A curve has equation $y = 3x^2 - 4x$. At the point P the tangent to this curve has gradient 2. Find the coordinates of P and hence the equation of the tangent.

8.

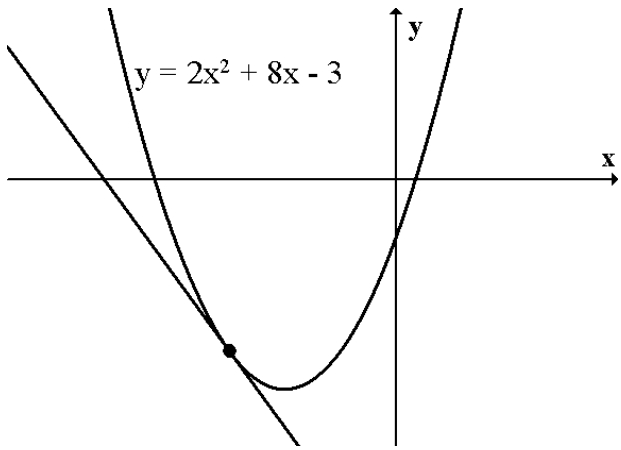

A curve has equation $y = 2x^2 + 8x - 3$.
A tangent to this curve has gradient -4.
Find the equation of this tangent.

9. A curve has equation $f(x) = x\sqrt{x}$. A tangent to this curve has gradient 3.
Find the equation of this tangent.

10.

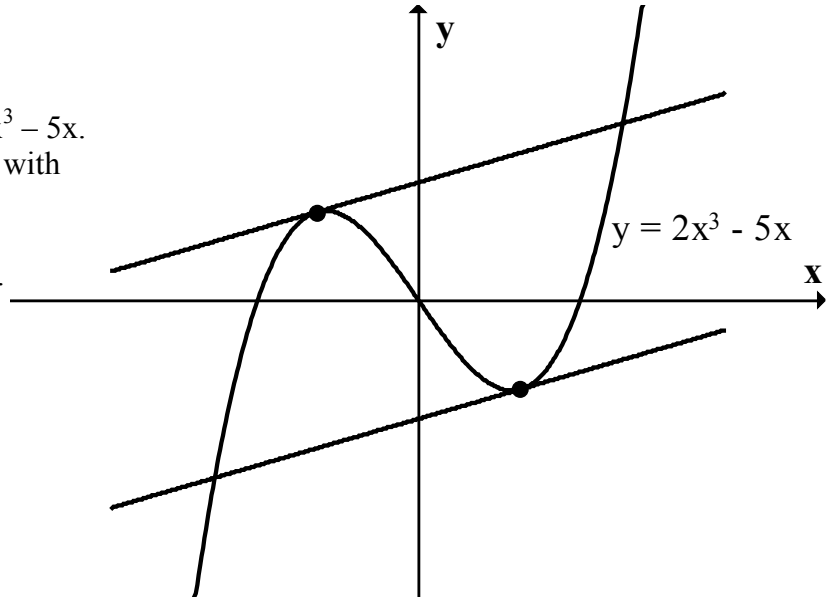

The diagram shows the curve $y = 2x^3 - 5x$.
There are two tangents to this curve with gradient 1.

Find the equations of these tangents.

11. A curve has equation $y = \dfrac{12}{\sqrt{x}}$. A tangent to this curve has gradient -6.
Find the equation of this tangent.

12.

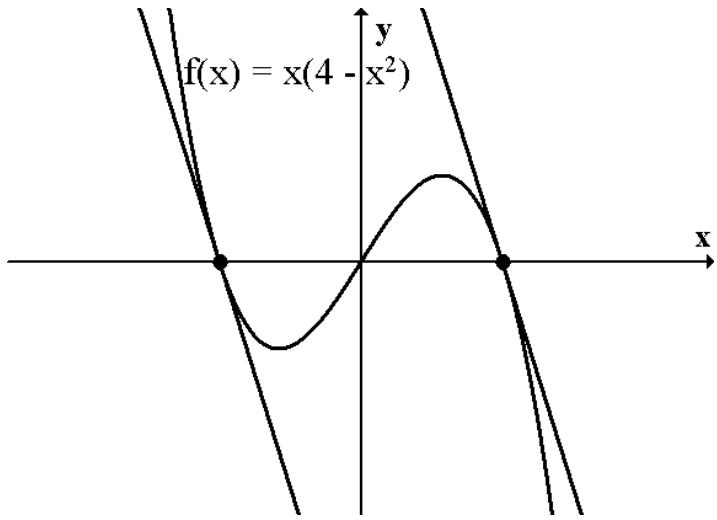

A curve has equation $f(x) = x(4 - x^2)$.

There are two tangents to this curve with gradient -8.

Find the equations of these tangents.